Name: _____

PRACTICE TUTORIAL

5-3 Additional Practice

Scan for Multimedia

1. Edith and Rashida are shooting free throws. Complete the ratio tables. Who has a better ratio of baskets to shots?

Edith

Baskets	1			4	5
Shots	3	6	9		

Rashida

Baskets	2			8	10
Shots	5	10	15		

2. In Mrs. Washington's class, there are 2 students in band for every 3 students in chorus. In Mr. Utley's class there are 5 students in band for every 7 students in chorus. Complete the ratio tables. Which class has a greater ratio of students in band to students in chorus?

Mrs. Washington's Class

Band	2				
Chorus	3				

Mr. Utley's Class

Band	5				
Chorus	7				

3. Aiko has 5 shirts for every 3 pairs of pants. Her brother Haro has 7 shirts for every 4 pairs of pants. Complete the ratio tables. Which sibling has a greater ratio of shirts to pants?

Aiko

Shirts	5				
Pants	3				

Haro

Shirts	7				
Pants	4				

In 4 and 5, complete the ratio tables to solve the problems.

4. Model with Math Every 5 days during the week, Morgan sleeps 40 hours. How many days would it take him to sleep 200 hours? MP.4

Morgan's Sleep Ratio Table

Days					
Hours of Sleep					

5. Reasoning Alice sleeps 50 hours every 6 days. Does Alice or Morgan have a greater days to hours of sleep ratio? Explain. MP.2

Alice's Sleep Ratio Table

Days					
Hours of Sleep					

6. Mrs. Henderson has 16 boys in her class of 24 students. Mr. Gregory has 18 boys in his class of 30 students. Which class has the greater ratio of boys to students? Explain.

7. Higher Order Thinking Jacob and Jordan are training for track season. Jacob did 39 sit-ups in 30 seconds. Jordan did 59 sit-ups in 50 seconds. Who will likely do more sit-ups in $2\frac{1}{2}$ minutes? Explain.

Assessment Practice

8. Jan makes a party punch that requires 2 gallons of orange juice for every $\frac{1}{2}$ gallon of lemonade. Matt's favorite party punch recipe calls for 3 gallons of orange juice for every 2 gallons of pineapple juice.

PART A

Complete the ratio tables.

Jan's Party Punch

Orange Juice (gal)				
Lemonade (gal)				

Matt's Party Punch

Orange Juice (gal)				
Pineapple Juice (gal)				

PART B

If Matt and Jan each make 10 gallons of punch, how many more gallons of orange juice would Jan use than Matt?